Name: _____

Circle the group(s) of ten, then write the total amount.

EXAMPLE

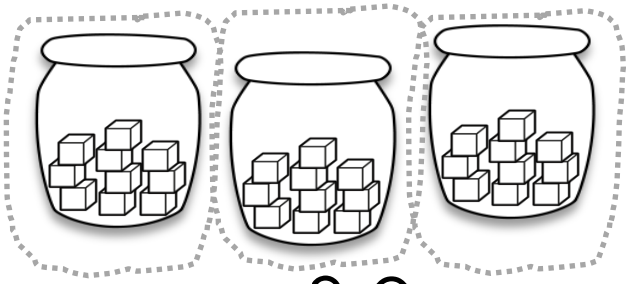

There are 30 cubes.

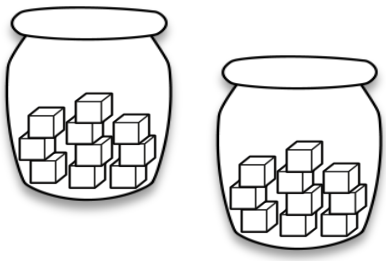

There are _____ cubes.

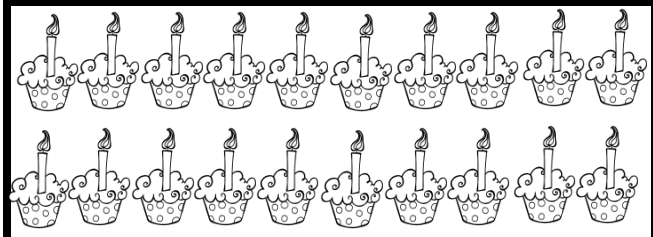

There are _____ cupcakes.

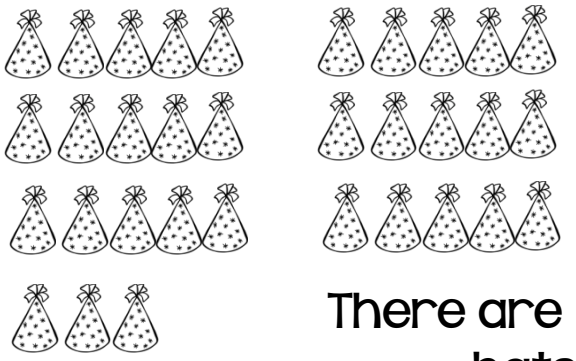

There are _____ hats.

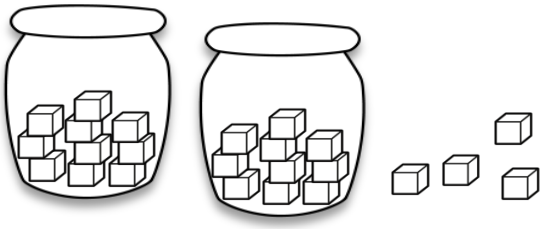

There are _____ cubes.

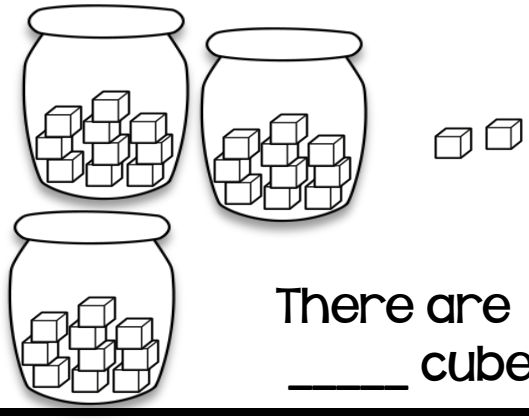

There are _____ cubes.

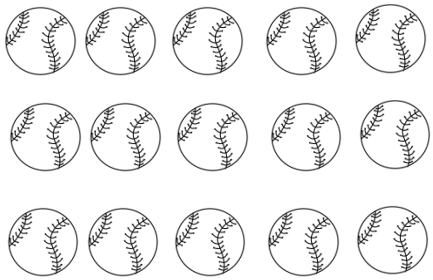

There are _____ baseballs.

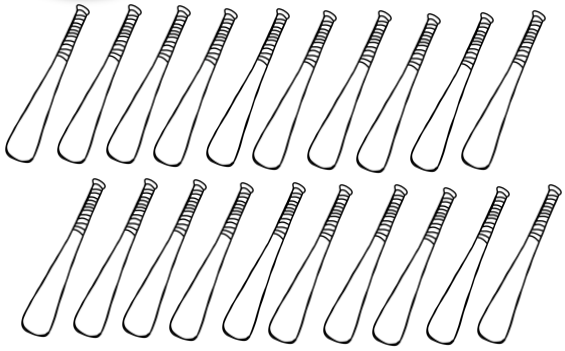

There are _____ bats.

©SHANON JUNEAU

Name: _____

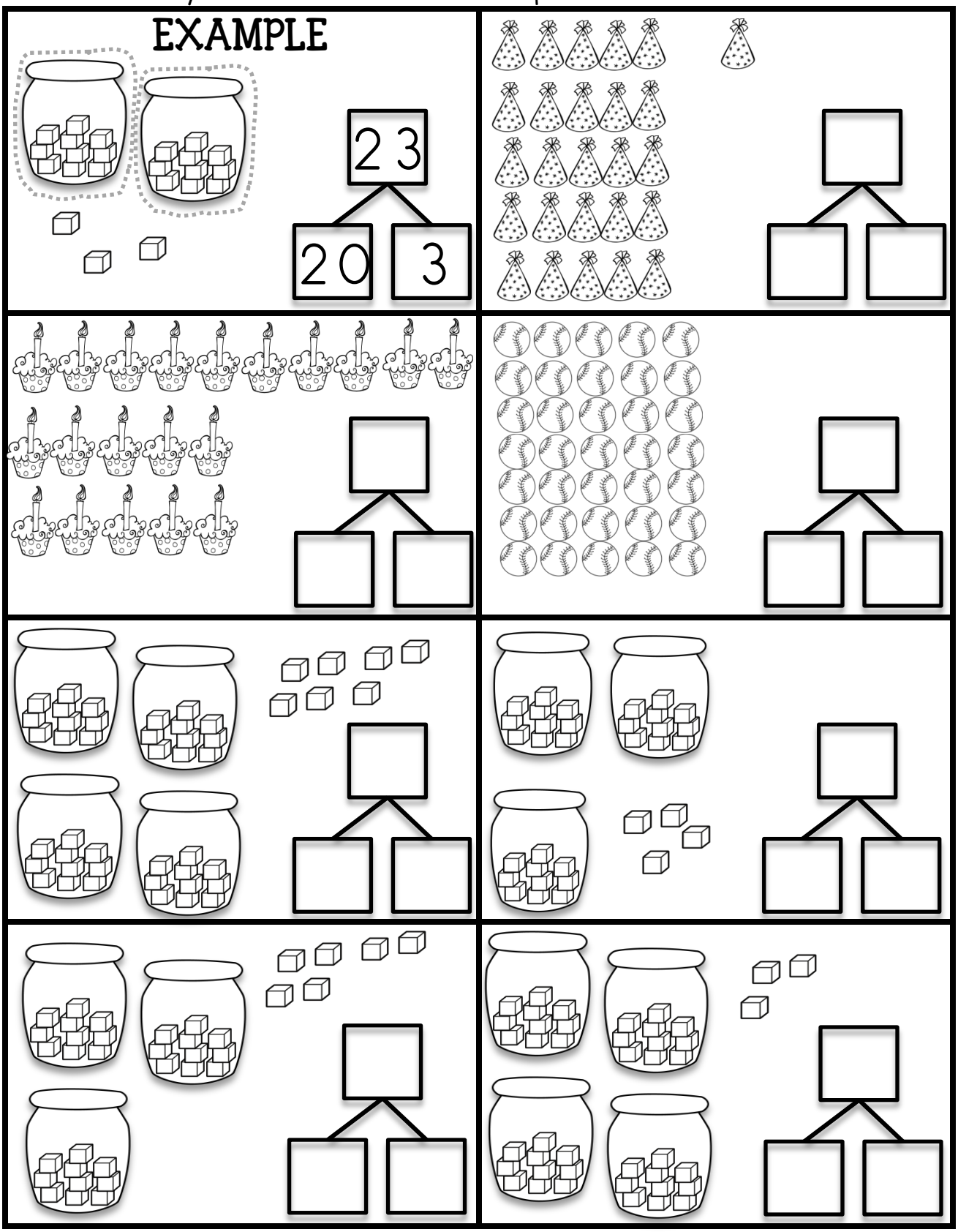

Circle the group(s) of ten. Then make a number bond for each picture. Use your tens as one of the parts.

©Shanon Juneau