Name_____ Date_____

Draw circles in the ten frames to match the equation. Write the total in the heart.

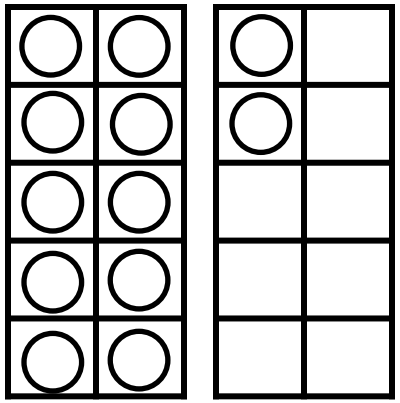

10 + 2 = 12

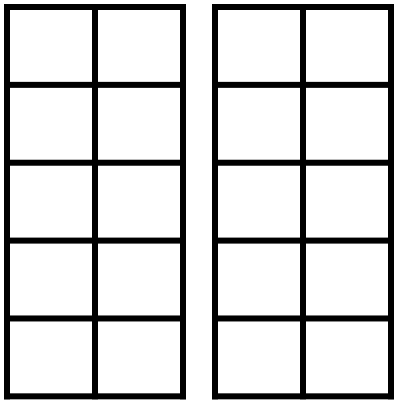

10 + 5 =

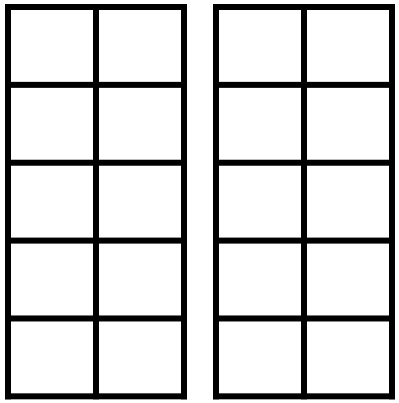

10 + 3 =

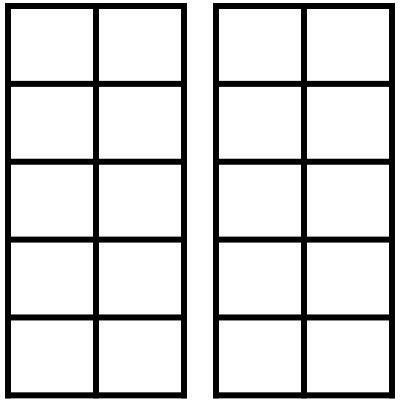

10 + 6 =

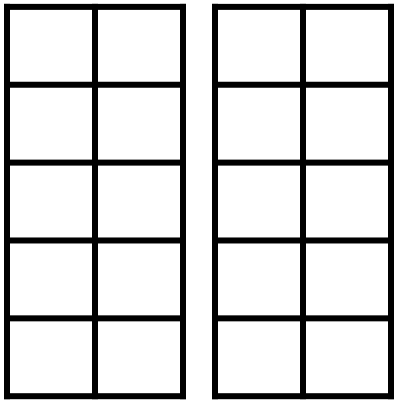

10 + 9 =

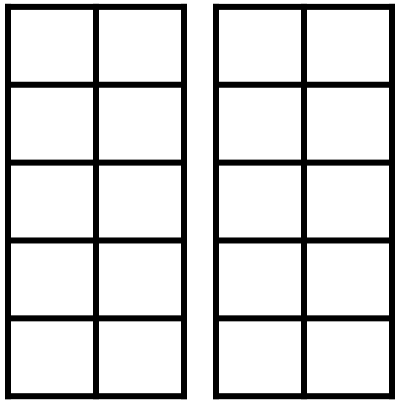

10 + 7 =

© 2014 My Happy Place - Susan Jennings